1.

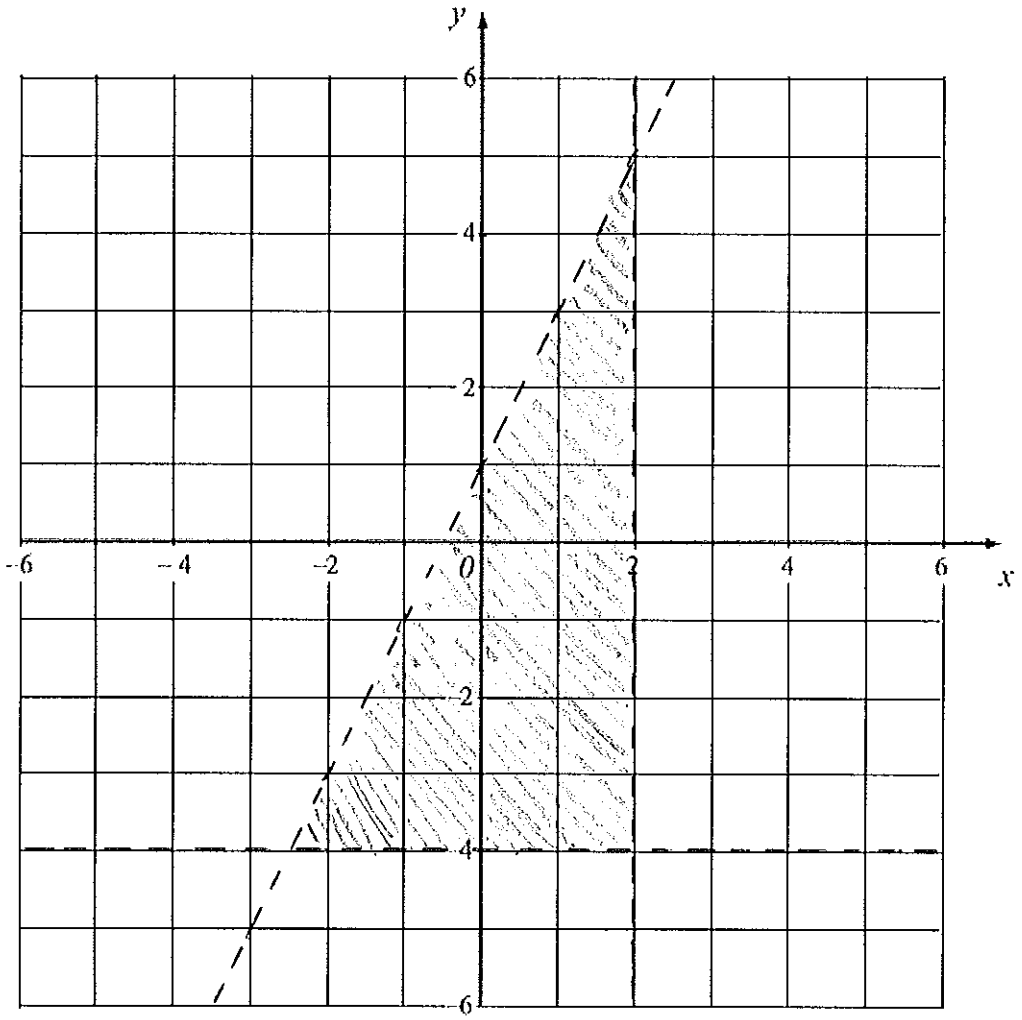

On the grid, shade the region that satisfies all three of these inequalities

$y > -4$ $\quad$ $x < 2$ $\quad$ $y < 2x + 1$

(Total for Question 19 = 4 marks)

2.

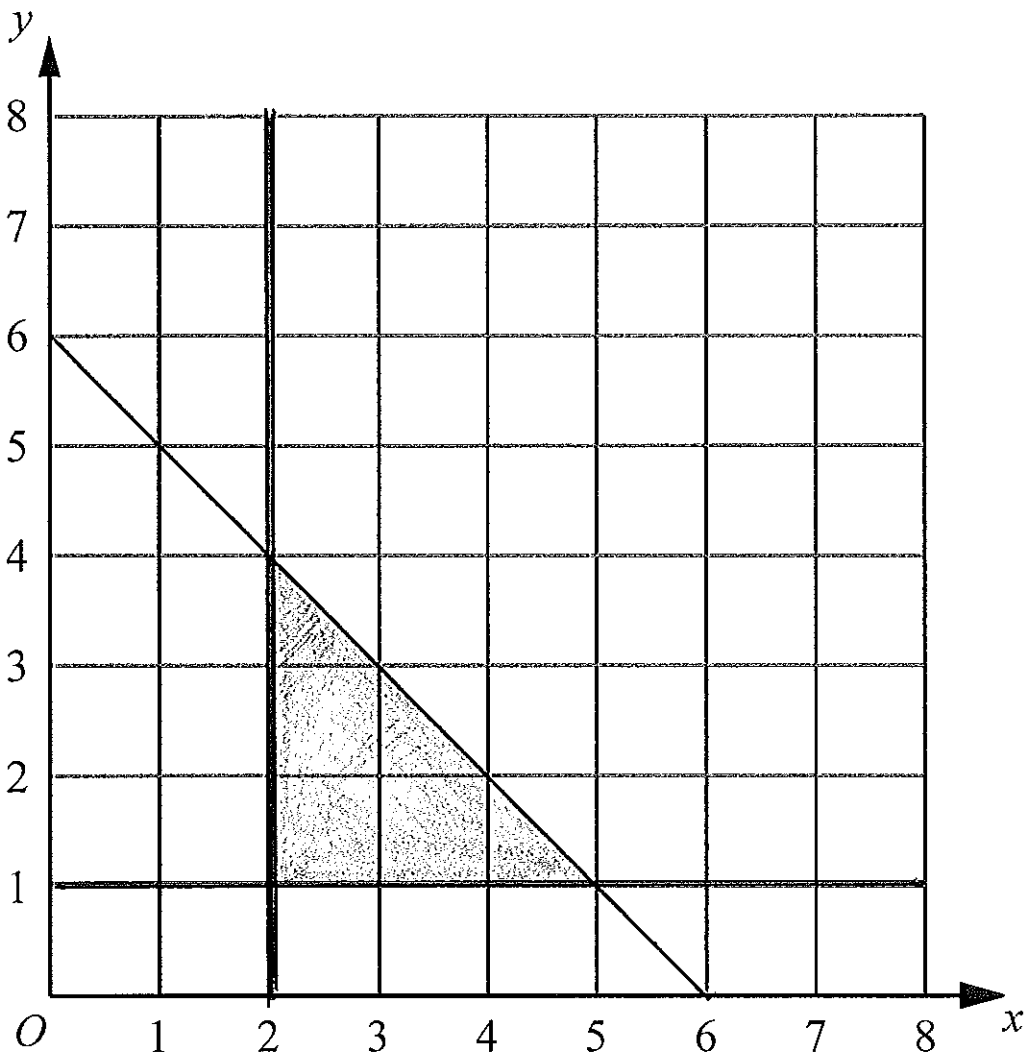

The region **R** satisfies the inequalities

$$x \geq 2, \quad y \geq 1, \quad x + y \leq 6$$

On the grid below, draw straight lines and use shading to show the region **R**.

(Total 3 marks)

3.

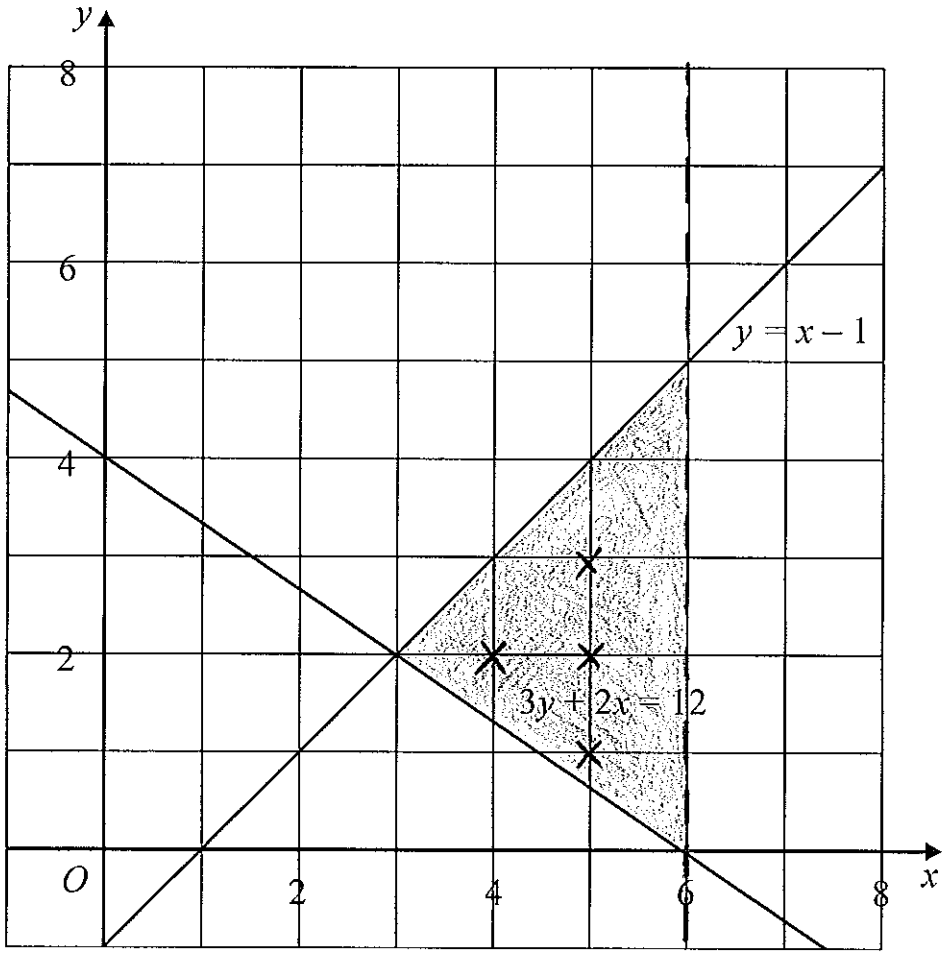

The graphs of the straight lines with equations

$3y + 2x = 12$ and

$y = x - 1$

have been drawn on the grid.

$3y + 2x > 12$ **$y < x - 1$** **$x < 6$**

x and y are integers.

On the grid, mark with a cross (×), each of the **four** points which satisfies **all** 3 inequalities.

(Total 3 marks)

4.

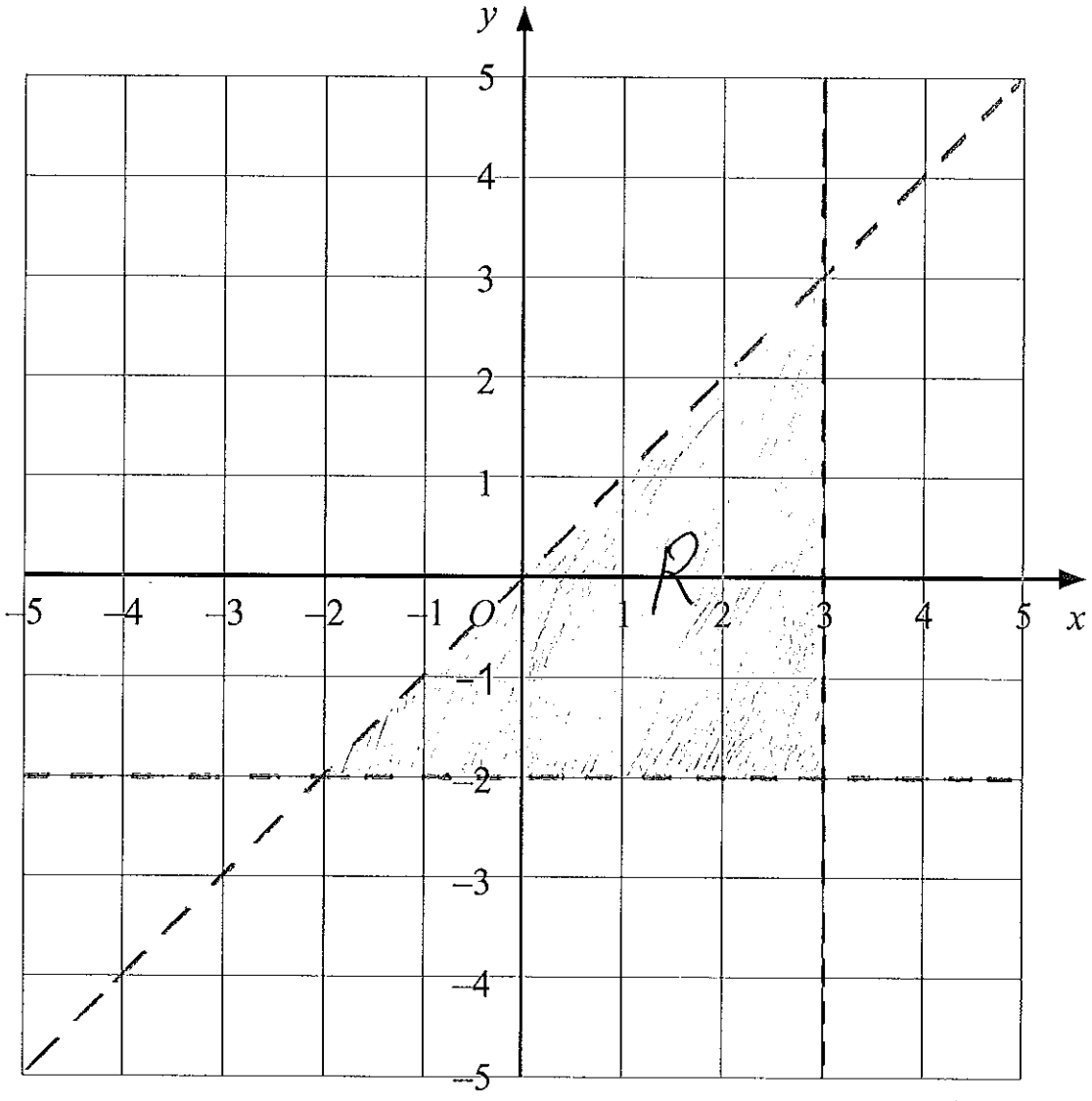

On the grid, show by shading, the region which satisfies all three of the inequalities.

$x < 3$ $\qquad$ $y > -2$ $\qquad$ $y < x$

Label the region **R**.

(Total 4 marks)

5.

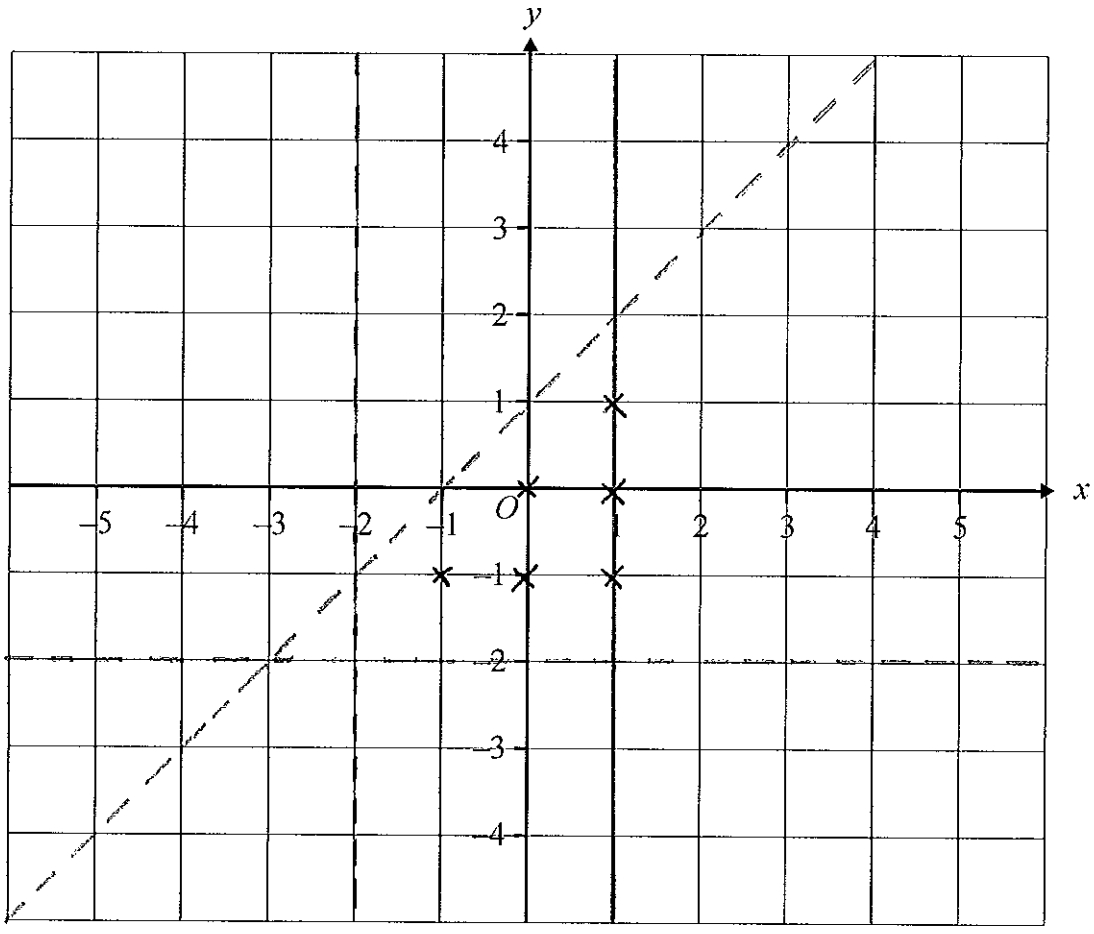

$-2 < x \leq 1 \qquad y > -2 \qquad y < x + 1$

x and y are integers.

On the grid, mark with a cross (✕), each of the six points which satisfies **all** these 3 inequalities.

(Total 3 marks)

6.

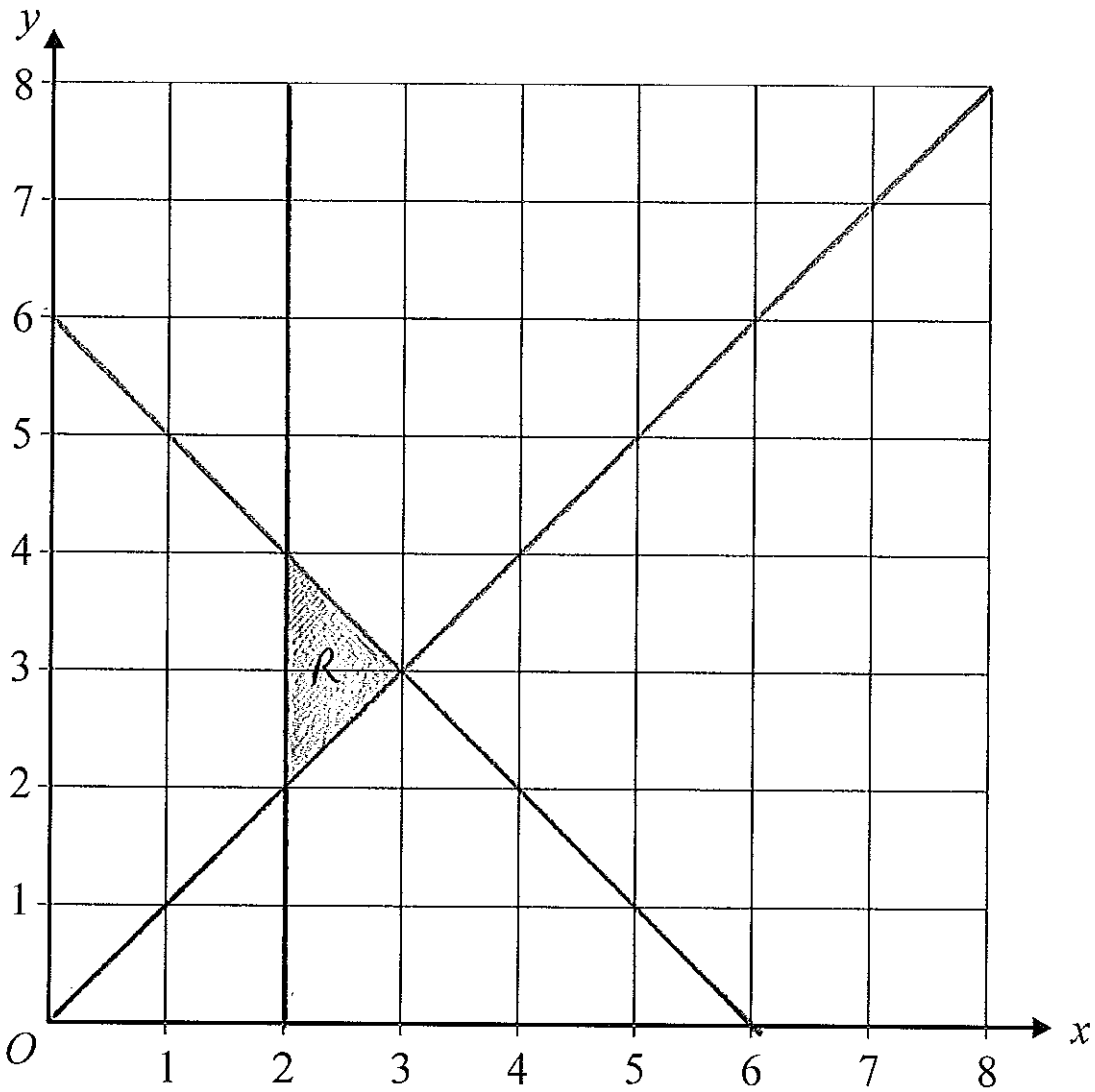

(a) On the grid below, draw straight lines and use shading to show the region **R** that satisfies the inequalities

$$x \geq 2 \qquad y \geq x \qquad x + y \leq 6$$

(3)

The point P with coordinates (x, y) lies inside the region **R**.
x and y are **integers**.

(b) Write down the coordinates of **all** the points of **R** whose coordinates are both integers.

(2,2) (2,3) (2,4) (3,3)

(2)
(Total 5 marks)

7.

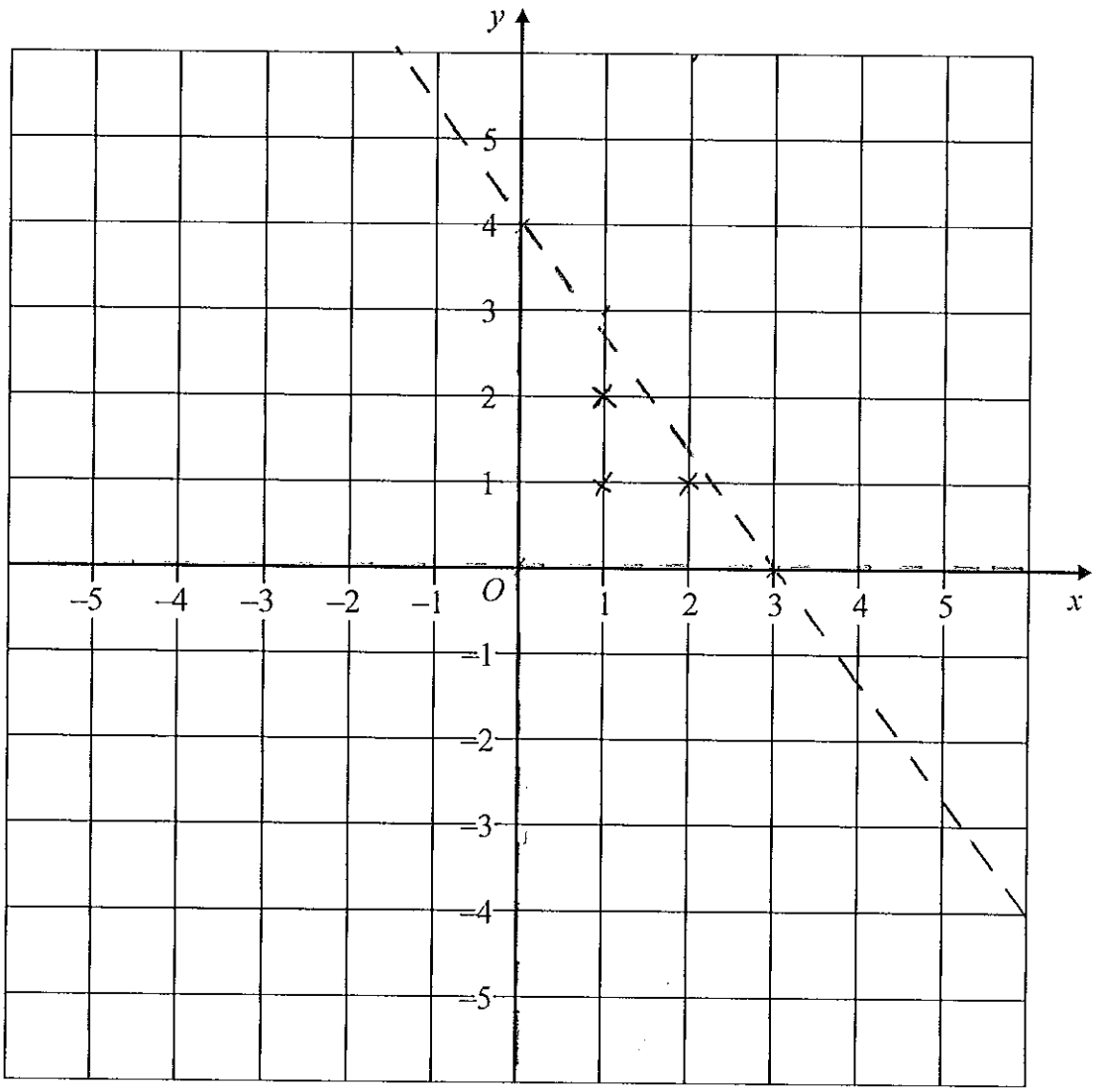

$4x + 3y < 12$, $y < 3x$, $y > 0$, $x > 0$

x and y are both integers.

On the grid, mark with a cross (×), each of the **three** points which satisfy **all** these four inequalities.

(3)
(Total 5 marks)